THE VILLAGE
INTERNATIONAL SCHOOL
"We Nurture Dreams"

AIM HIGH, TOGETHER WE FLY

Question Bank- Answer Key

Grade: 5

Subject: Mathematics

Chapter 1: Geometry

A. Choose the correct answer.

1. b. obtuse

2. a. acute

3. d. straight

4. b. line segment

B. Match the following.

5.

Group 1	Group 2
(i) Acute angle	(a) 180 degree
(ii) Straight angle	(b) 90 degree to 180 degree
(iii) Right angle	(c) 0 degree to 90 degree
(iv) Obtuse angle	(d) 90 degree

C. Answer the following.

6.

(a) 110°

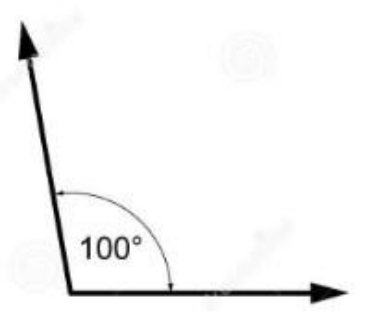

(b) 45°

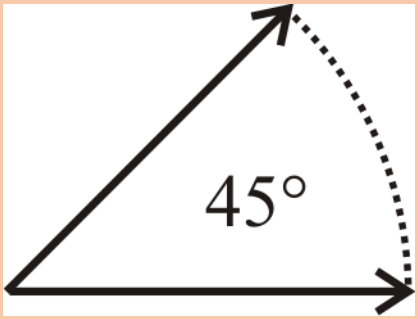

(c) 90°

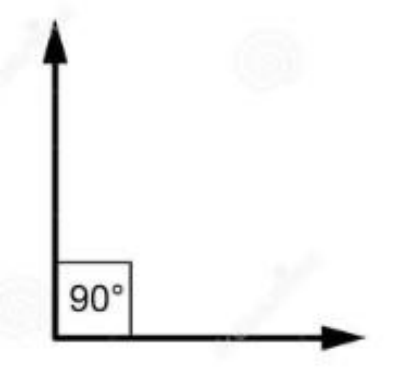

7. Draw any 4 types of angles and write their name.

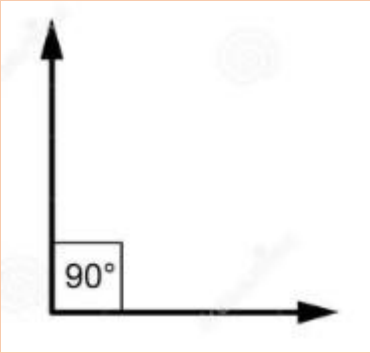

Right angle

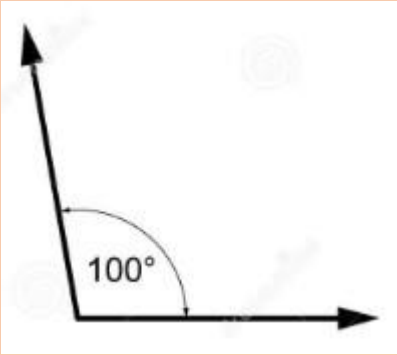

Obtuse angle

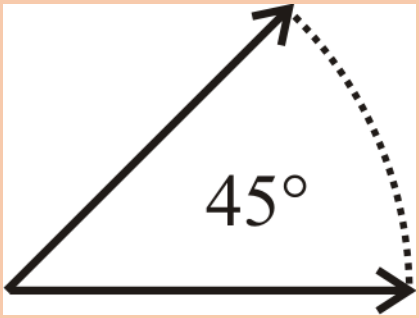

Acute angle

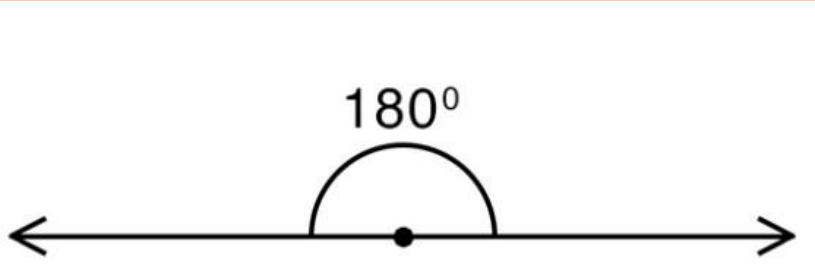

Straight angle